GCE AS/A LEVEL – NEW

2305U20-1

S19-2305U20-1

THURSDAY, 16 MAY 2019 – AFTERNOON

FURTHER MATHEMATICS – AS unit 2
FURTHER STATISTICS A

1 hour 30 minutes

2305U201
01

ADDITIONAL MATERIALS

In addition to this examination paper, you will need:

- a WJEC pink 16-page answer booklet;
- a Formula Booklet;
- a calculator;
- statistical tables (RND/WJEC Publications).

INSTRUCTIONS TO CANDIDATES

Use black ink or black ball-point pen.

Answer **all** questions.

Sufficient working must be shown to demonstrate the **mathematical** method employed.

Answers without working may not gain full credit.

Unless the degree of accuracy is stated in the question, answers should be rounded appropriately.

INFORMATION FOR CANDIDATES

The maximum mark for this paper is 70.

The number of marks is given in brackets at the end of each question or part-question.

You are reminded of the necessity for good English and orderly presentation in your answers.

© WJEC CBAC Ltd.

Reminder: *Sufficient working must be shown to demonstrate the* ***mathematical*** *method employed.*

1. *(a)* Sketch a scatter diagram of a dataset for which Spearman's rank correlation coefficient is +1, but the product moment correlation coefficient is less than 1. [2]

Two judges were judging cheese at the UK Cheese Festival. There were 8 blue cheeses in a particular category. The rankings are shown below.

Cheese	**A**	**B**	**C**	**D**	**E**	**F**	**G**	**H**
Judge 1	1	5	8	7	6	4	3	2
Judge 2	1	3	8	5	2	4	6	7

(b) Calculate Spearman's rank correlation coefficient for this dataset. [3]

(c) By sketching a scatter diagram of the rankings, or otherwise, comment on the extent to which the judges agree. [2]

2. The probability of winning a certain game at a funfair is p. Aman plays the game 5 times and Boaz plays the game 8 times. The independent random variables X and Y denote the number of wins for Aman and Boaz respectively.

(a) Given that $\mathrm{E}(XY) = 6{\cdot}4$, calculate p. [3]

(b) Find $\mathrm{Var}(XY)$. [6]

3. The number of claims made to the home insurance department of an insurance company follows a Poisson distribution with mean 4 per day.

(a) Find the probability that more than 11 claims are made in a 2-day period. [3]

The number of claims made in a day to the pet insurance department of the same company follows a Poisson distribution with parameter λ. An insurance company worker notices that the probability of two claims being made in a day is three times the probability of four claims being made in a day.

(b) Determine the value of λ. [3]

The car insurance department models the length of time between claims for drivers aged 17 to 21 as an exponential distribution with mean 10 months. Rachel is 17 years old and has just passed her test. Her father says he will give her the car that they share if she does not make a claim in the first 12 months.

(c) What is the probability that her father gives her the car? [3]

4.

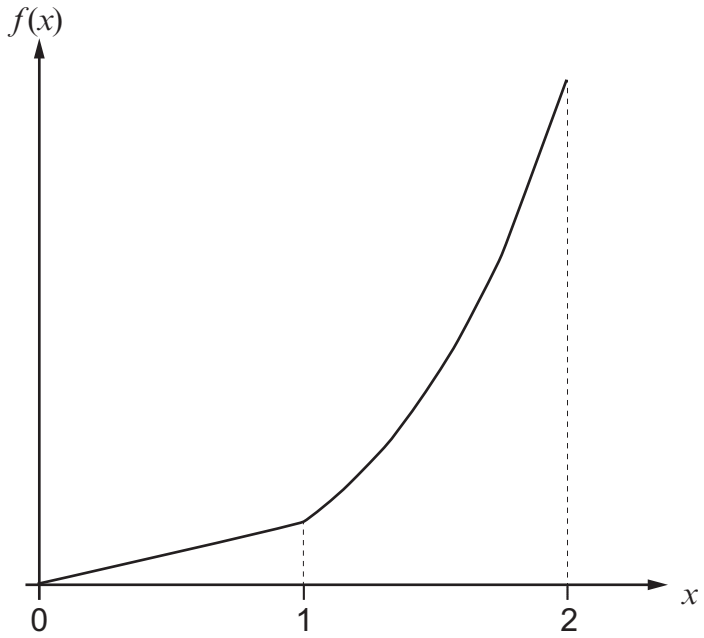

The continuous random variable, X, has the following probability density function

$$f(x) = \begin{cases} kx & \text{for} \quad 0 \leqslant x < 1, \\ kx^3 & \text{for} \quad 1 \leqslant x \leqslant 2, \\ 0 & \text{otherwise,} \end{cases}$$

where k is a constant.

(a) Show that $k = \frac{4}{17}$. [4]

(b) Determine E(X). [4]

(c) Calculate E(3X – 1) and Var(3X – 1). [7]

2305U201
03

TURN OVER

5. Chris is investigating the distribution of birth months for ice hockey players. He collects data for 869 randomly chosen National Hockey League (NHL) players. He decides to carry out a chi-squared test. Using a spreadsheet, he produces the following output.

	A	B	C	D
1	**Birth Month**	**Observed**	**Expected**	**Chi-Squared Contributions**
2	Jan-Mar	259	217.25	8.023302647
3	Apr-June	232	217.25	1.001438435
4	Jul-Sept	200	217.25	1.369677791
5	Oct-Dec	178	217.25	7.091196778
6	Total	869	869	17.48561565
7				
8			p value	
9			0.000561458	
10				

(a) By considering the output, state the null hypothesis that Chris is testing. State what conclusion Chris should reach and explain why. [3]

Chris now wonders if Premier League football players' birth months are distributed uniformly throughout the year. He collects the birth months of 75 randomly selected Premier League footballers. This information is shown in the table below.

Jan	Feb	Mar	Apr	May	Jun	Jul	Aug	Sep	Oct	Nov	Dec
3	7	11	4	12	2	6	6	5	8	5	6

(b) Carry out the chi-squared goodness of fit test at the 10% significance level that Chris should use to conduct his investigation. [8]

6.

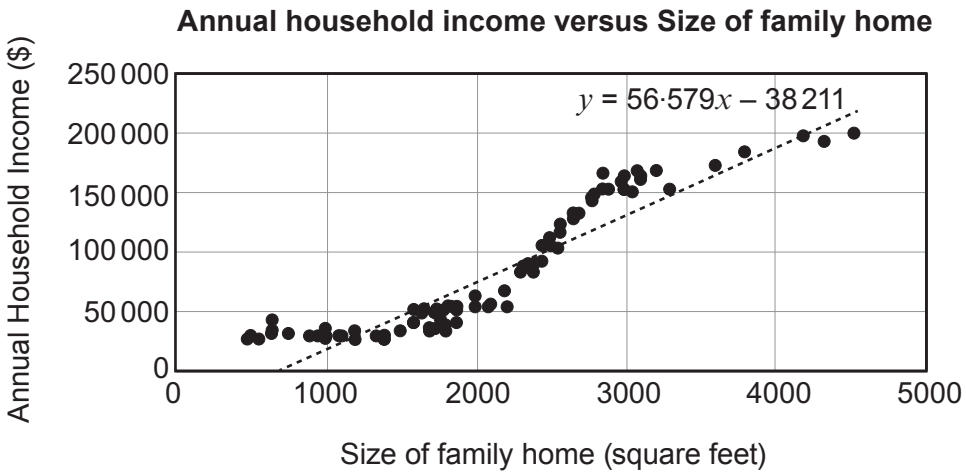

The University of Arizona surveyed a large number of households. One purpose of the survey was to determine if annual household income could be predicted from size of family home.

The graph of *Annual household income*, y, versus *Size of family home*, x, is shown below.

(a) State the limitations of using the regression line above with reference to the scatter diagram. [1]

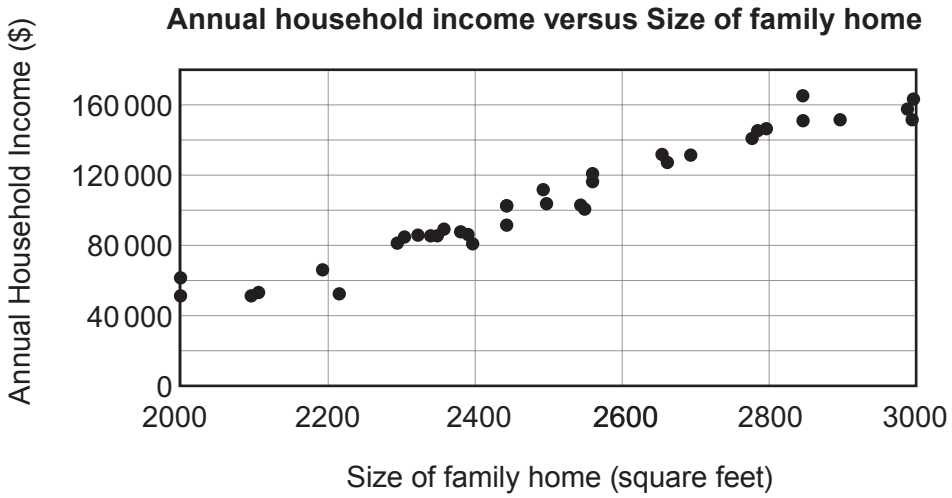

The data for size of family homes between 2000 and 3000 square feet are shown in the diagram below.

Summary statistics for these data are as follows.

$\sum x = 93160$ $\sum y = 3\,907\,142$ $n = 37$

$S_{xx} = 2\,869\,673{\cdot}03$ $S_{yy} = 44\,312\,797\,167$ $S_{xy} = 348\,512\,820{\cdot}6$

(b) Calculate the equation of the least squares regression line to predict *Annual household income* from *Size of family home* for these data. [5]

TURN OVER

7. An article published in a medical journal investigated sports injuries in adolescents' ball games: football, handball and basketball. In a study of 906 randomly selected adolescent players in the three ball games, 379 players incurred injuries over the course of one year of playing the sport. Rhian wants to test whether there is an association between the site of injury and the sport played. A summary of the injuries is shown in the table below.

		Site of injury							
	Observed values	**Shoulder/ Arm**	**Hand/ Fingers**	**Thigh/ Leg**	**Knee**	**Ankle**	**Foot**	**Other**	**Total**
Sport	**Football**	8	3	45	36	51	36	12	191
	Handball	14	26	6	15	42	6	6	115
	Basketball	4	28	4	4	22	1	10	73
	Total	26	57	55	55	115	43	28	379

(a) Calculate the values of *A*, *B*, *C* in the tables below. [4]

		Site of injury						
	Expected values	**Shoulder/ Arm**	**Hand/ Fingers**	**Thigh/ Leg**	**Knee**	**Ankle**	**Foot**	**Other**
Sport	**Football**	13·1029	28·7256	27·7177	27·7177	57·9551	21·6702	14·1108
	Handball	7·8892	17·2955	16·6887	16·6887	*A*	13·0475	8·4960
	Basketball	5·0079	10·9789	10·5937	10·5937	22·1504	8·2823	5·3931

		Site of injury						
	Chi-Squared Contributions	**Shoulder/ Arm**	**Hand/ Fingers**	**Thigh/ Leg**	**Knee**	**Ankle**	**Foot**	**Other**
Sport	**Football**	1·98732	23·03890	10·77575	2·47484	*B*	9·47586	0·31575
	Handball	4·73333	4·38079	*C*	0·17087	1·44690	3·80664	0·73331
	Basketball	0·20286	26·38865	4·10400	4·10400	0·00102	6·40306	3·93521

(b) Given that the test statistic, X^2, is 116·16, carry out the significance test at the 5% level. [5]

(c) Which site of injury most affects the conclusion of this test? Comment on your answer. [2]

Rhian also analyses the data on the type of contact that caused the injuries and the sport in which they occur, shown in the table below.

Observed values	**Ball**	**Opponent**	**Surface**	**None**	**Total**
Football	17	68	17	92	194
Handball	23	34	19	38	114
Basketball	28	17	12	14	71
Total	68	119	48	144	379

The chi-squared test statistic is 46·0937. Rhian notes that this value is smaller than 116·16, the test statistic in part *(b)*. She concludes that there is weaker evidence for association in this case than there was in part *(b)*.

(d) State Rhian's misconception and explain what she should consider instead. [2]

END OF PAPER